Y1 Simplify Maths 1.2.21

Complete the subtraction problems using the number line to show jumps.

12—3 =	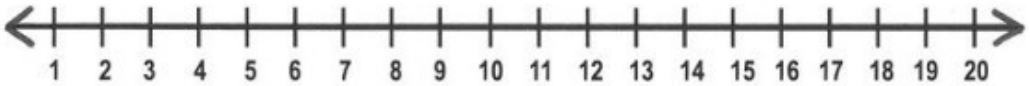
13—5 =	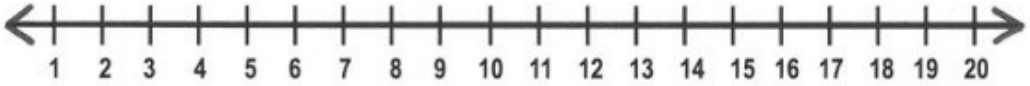
18—1 =	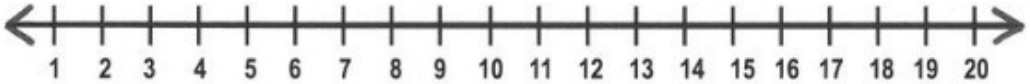
15—6 =	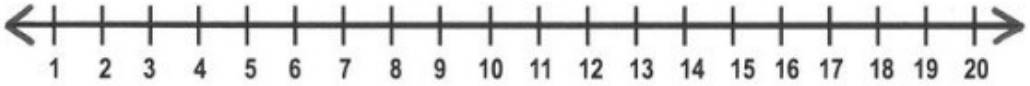
19—2 =	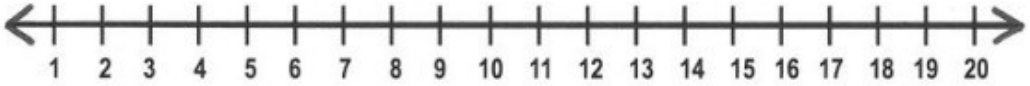
20—5 =	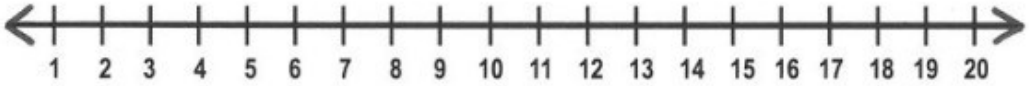
16—3 =	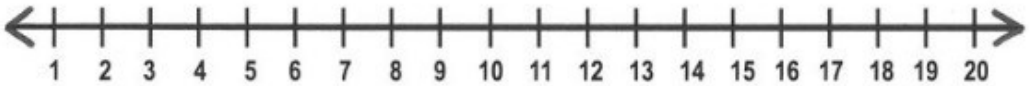
14—6 =	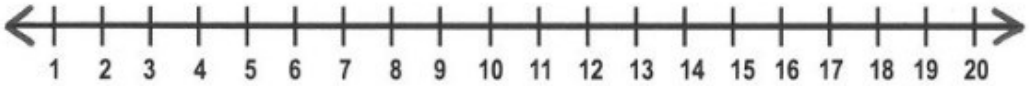
15—2 =	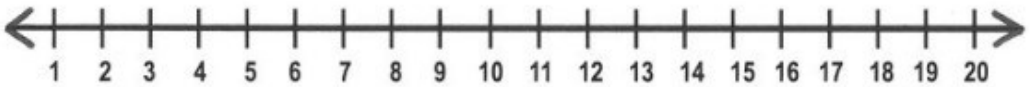
17—4 =	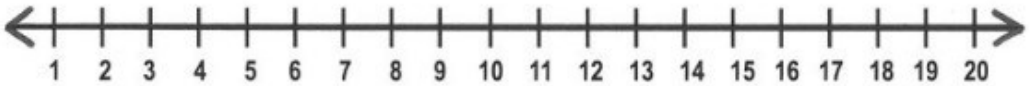
18—7 =	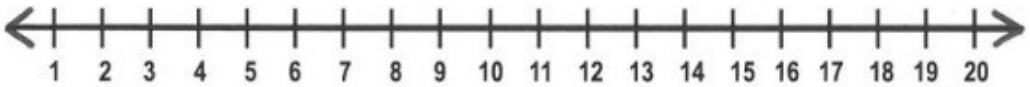