LO: I can recognise numbers 11 – 20.

Can you write and show the number?

Numeral	Representation
	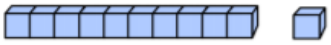
15	
	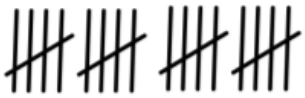
18	
	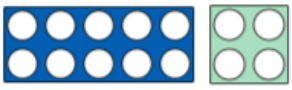
16	
	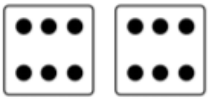
13	

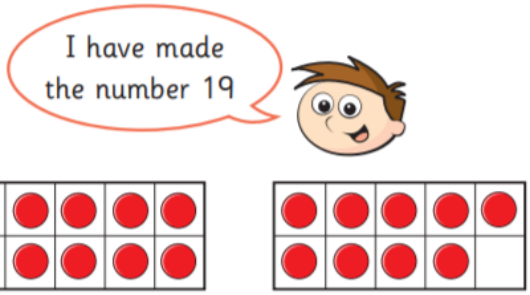

Has Teddy made the number 19?

Draw counters on the tens frame to show a number. There are lots of possible answers.

a	Between 11 and 20.	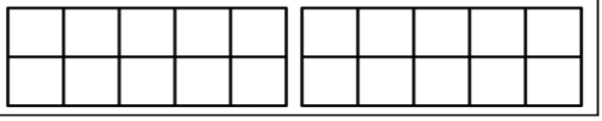
b	More than 17, but less than 19.	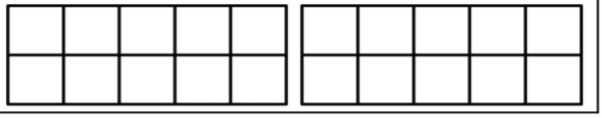
c	Equal to 9 + 6.	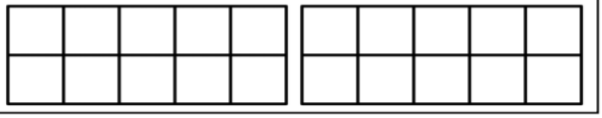
d	Equal to 20 – 4.	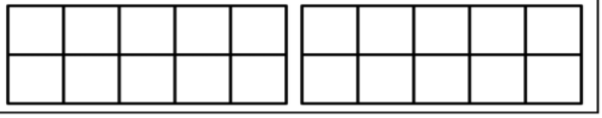